□ □ + _____ = □ □ □ □

_____ + ○ ○ ○ = ○ ○ ○ ○ ○

_____ + ✿ = ✿ ✿ ✿

💧 💧 💧 💧 + ___ = 💧 💧 💧 💧 💧

☆ ☆ + _____ = ☆ ☆ ☆

_____ + ⚡ ⚡ = ⚡ ⚡ ⚡ ⚡ ⚡

☺ ☺ ☺ ☺ + ____ = ☺ ☺ ☺ ☺ ☺ ☺

△ + _____ = △ △ △ △

How Many More?

Doodle Art Alley ©